Math – Greater, Less, or Equal

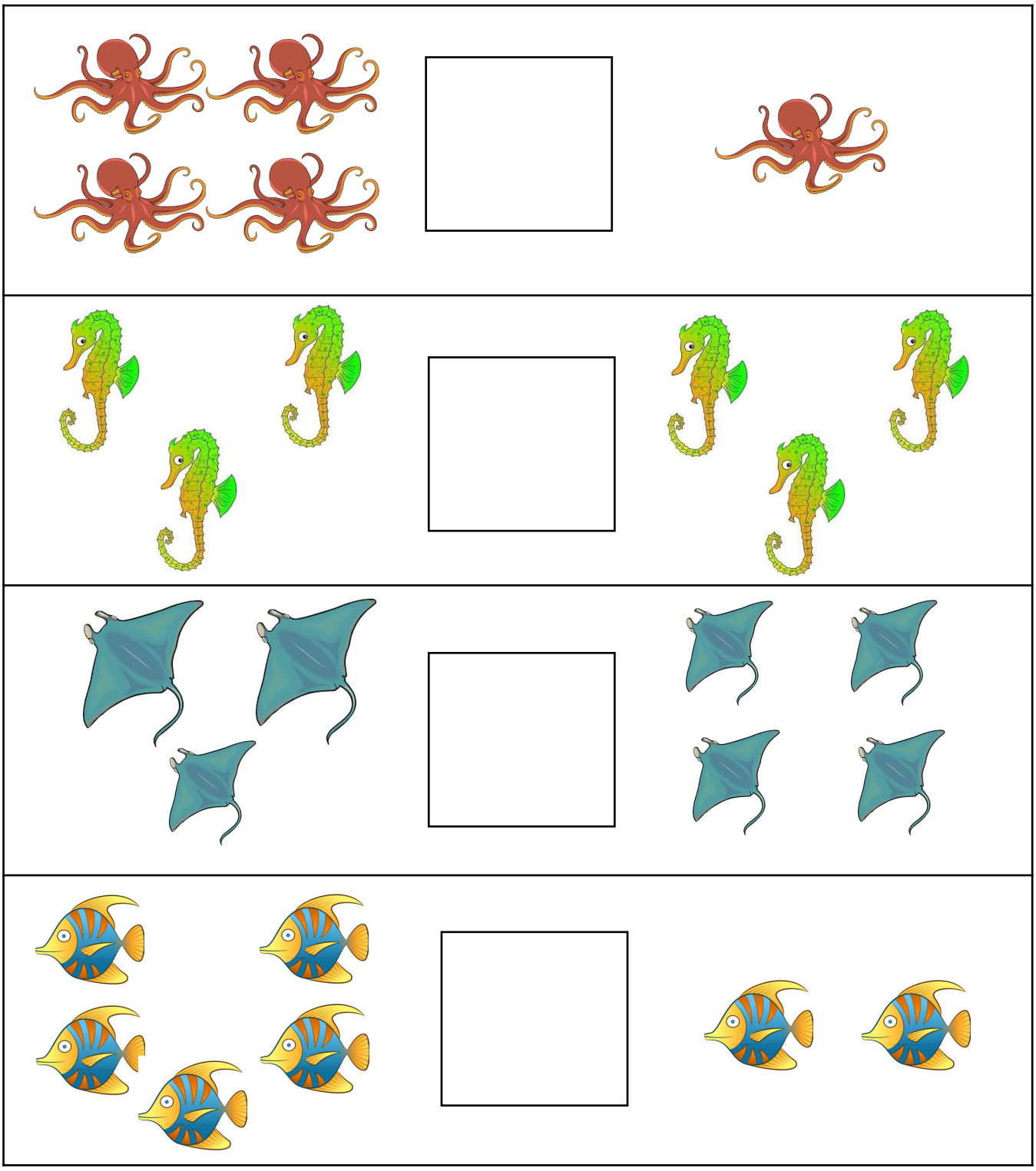

Count the pictures within each row. Correctly fill in the empty squares with one of the three mathematical signs below.

< > =

Greenwood 2020

Math – Greater or Less

Correctly fill in the empty squares with one of the three mathematical signs below.

< >

5		3
6		9
8		2
7		4

Greenwood 2020