Main Theme: Exotic Animals

Greenwood 2020

Math: Counting Animals – Numbers and Quantities

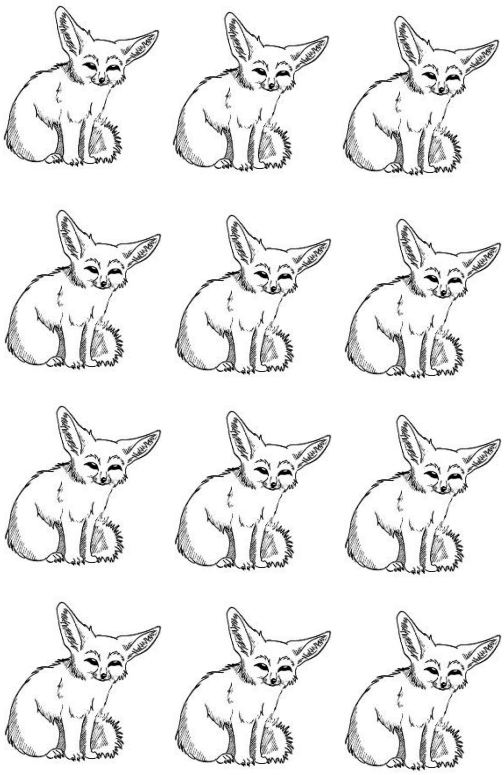

Instructions: Within each box, mark the correct number that matches the quantity of animals.

15

12

11

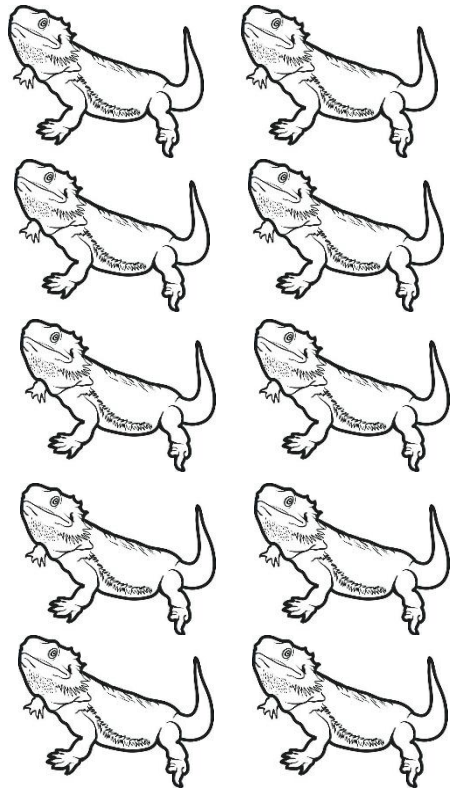

10

13

14

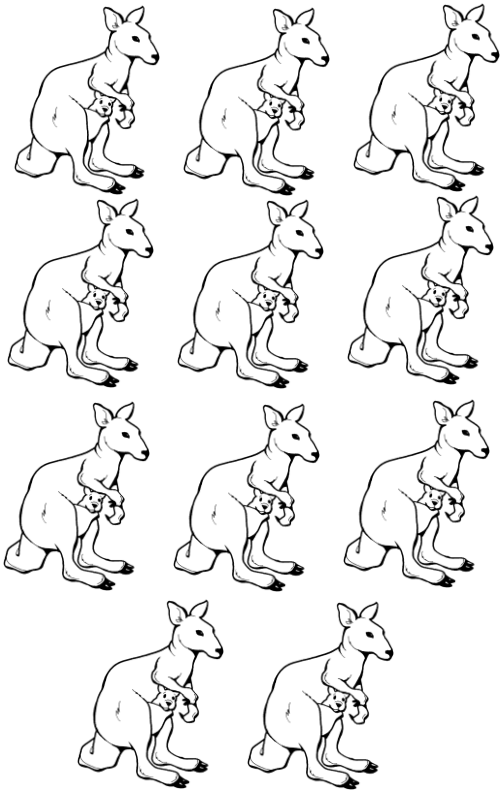

16

9

11

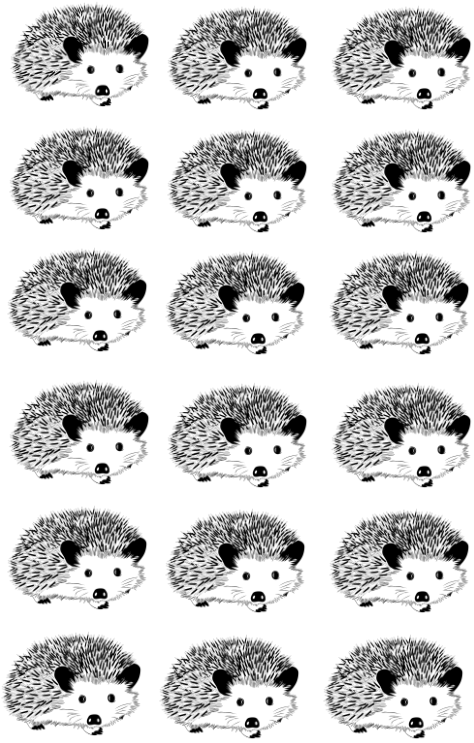

18

17

19